Prénom : ..... Date : .....

1.

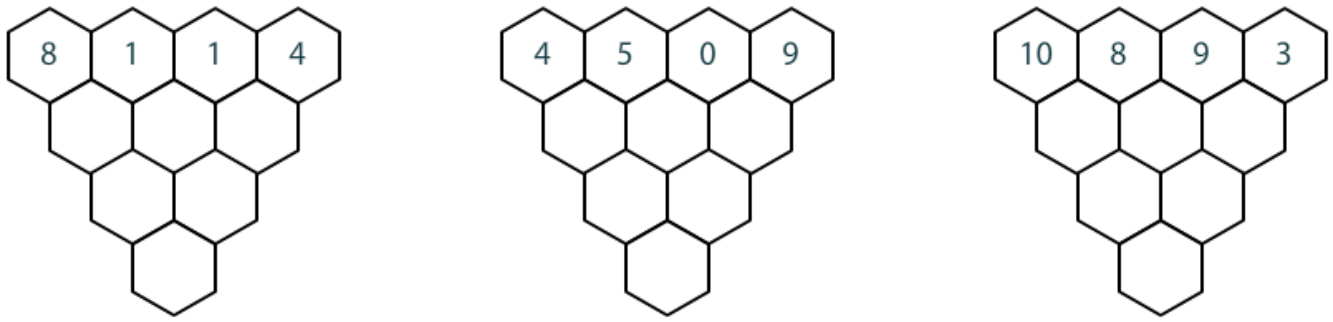

Complète les cascades additives suivantes :

2.

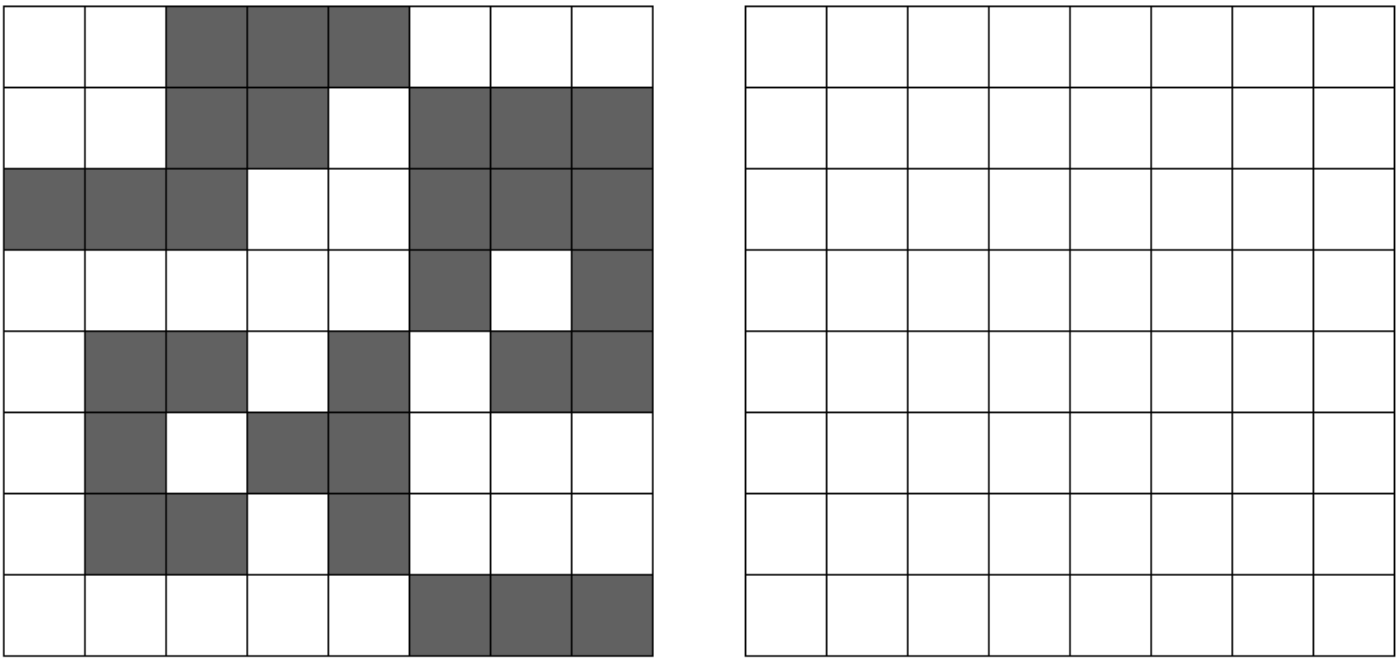

Reproduis le dessin de gauche sur la grille de droite !

3. Léo a 20 billes. Louise en a 40 de plus. Combien Louise a-t-elle de billes ?

Réponse : .....